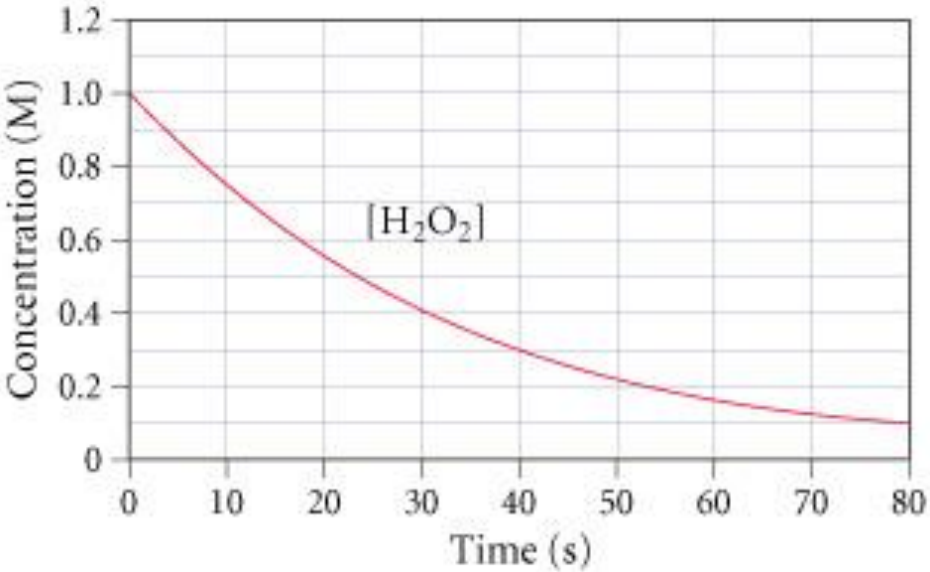

Practice Problem #1: What is the instantaneous rate at 30 seconds for the decomposition of hydrogen peroxide?

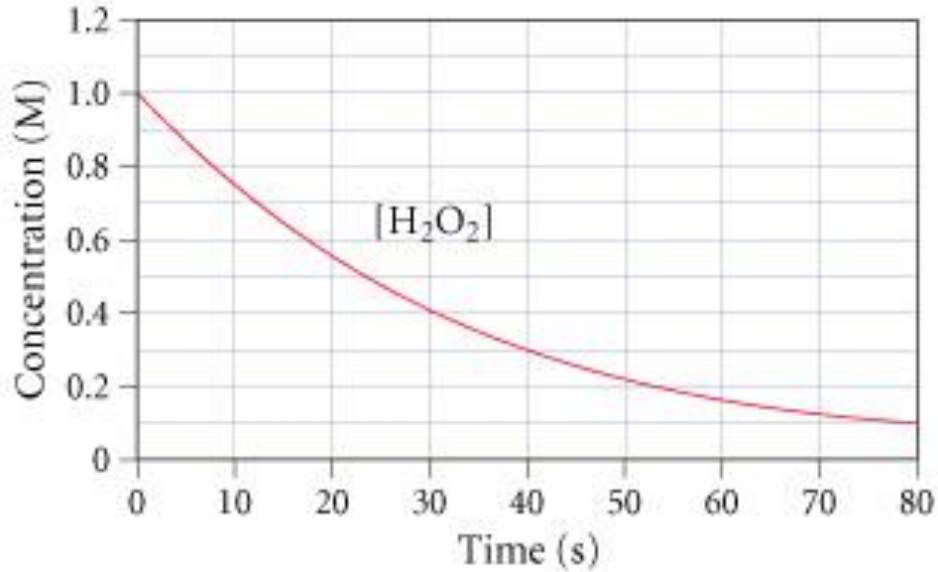

Practice Problem #1: What is the instantaneous rate at 30 seconds for the decomposition of hydrogen peroxide?

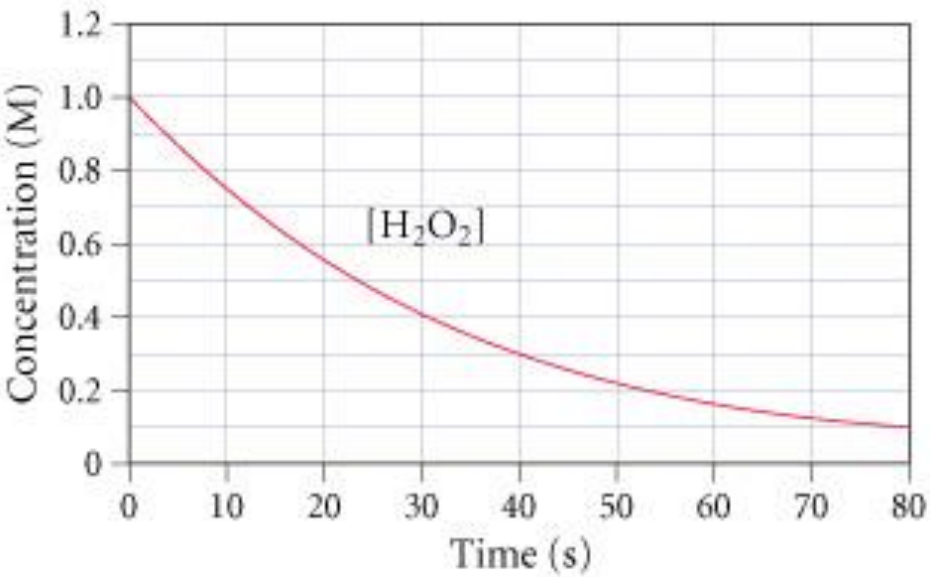

Practice Problem #1: What is the instantaneous rate at 30 seconds for the decomposition of hydrogen peroxide?

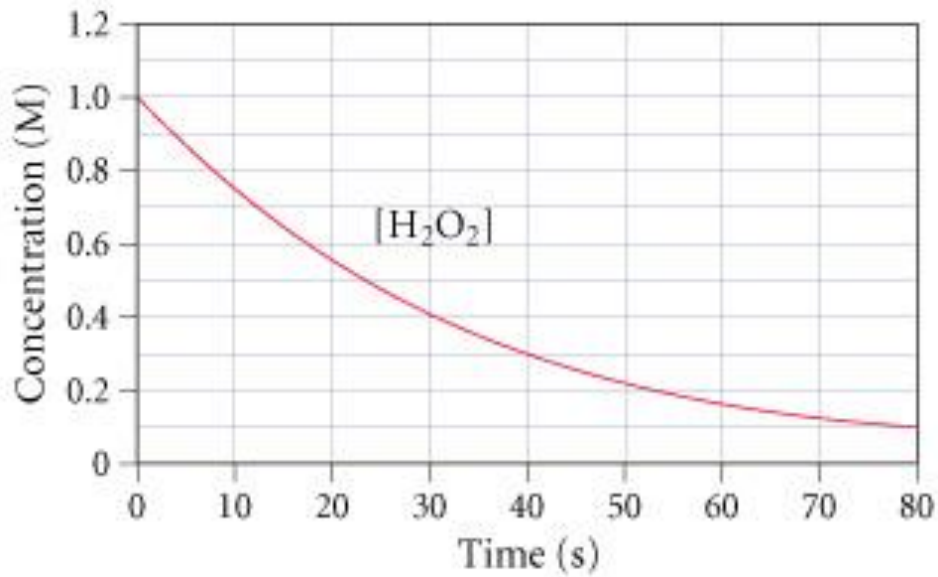

Practice Problem #1: What is the instantaneous rate at 30 seconds for the decomposition of hydrogen peroxide?