Grudge Ball!

XXXXXXXX

Spring Final Exam Review

Semester 1 + Chapter 8

#1 - How many atoms are in one molecule of $Mg_3(PO_4)_2$?

TABLE 1

#2 - What particle did Thompson discover and name his experiment that proved it.

TABLE 2

#3 - What is the empirical formula for the following molecule: $C_{12}H_{22}O_{11}$?

TABLE 3

#4 - This is the electron configuration for what element?

$1s^2\ 2s^2\ 2p^6\ 3s^2\ 3p^6\ 4s^2\ 3d^6$

TABLE 4

#5 - This is the electron configuration for what ion?

$1s^2\ 2s^2\ 2p^6\ 3s^2\ 3p^6\ 3d^6$

TABLE 5

#6 -

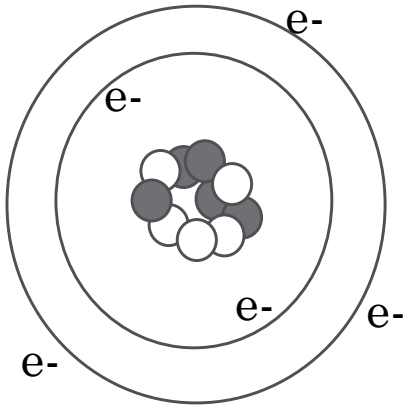

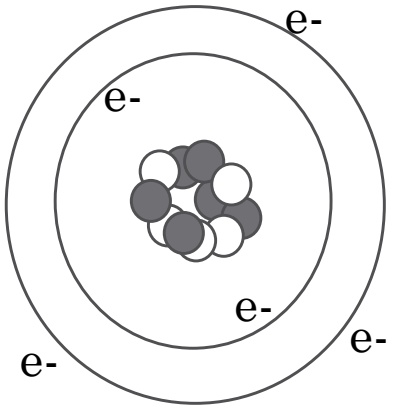

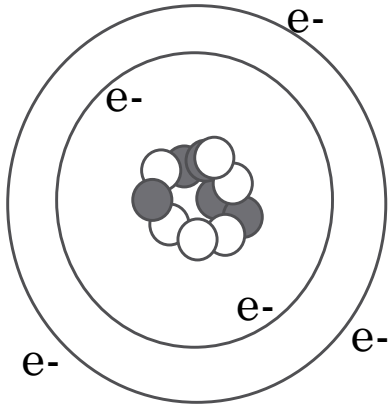

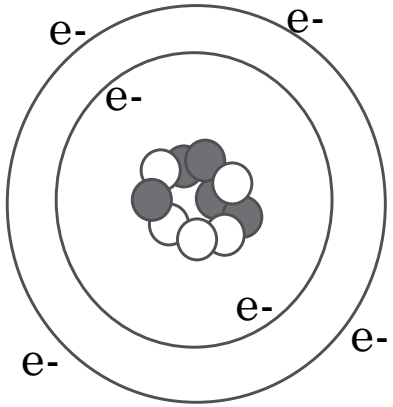

Do any of the following atoms represent isotopes of Atom A? If so, which one(s) and why?

Atom A

5 protons
5 neutrons
5 electrons

Atom B

6 protons
5 neutrons
5 electrons

Atom C

5 protons
6 neutrons
5 electrons

Atom D

5 protons
5 neutrons
6 electrons

TABLE 6

#7 - What is the percent composition of CH_4?

TABLE 7

#8 - Give the name and write out the noble gas notation for the element below.

$1s^2\ 2s^2\ 2p^6\ 3s^2\ 3p^6\ 4s^2\ 3d^{10}\ 4p^6\ 5s^2$

TABLE

8

#9 - Adipic acid contains 49.32% C, 43.84% O, and 6.85% H by mass. What is the empirical formula of adipic acid?

TABLE 1

#10 - Name the FOUR <u>states</u> of matter (not phases!)

TABLE 2

#11 - Name the SIX phase changes
<u>Bonus X:</u> give an example of each.

TABLE 3

#12 -

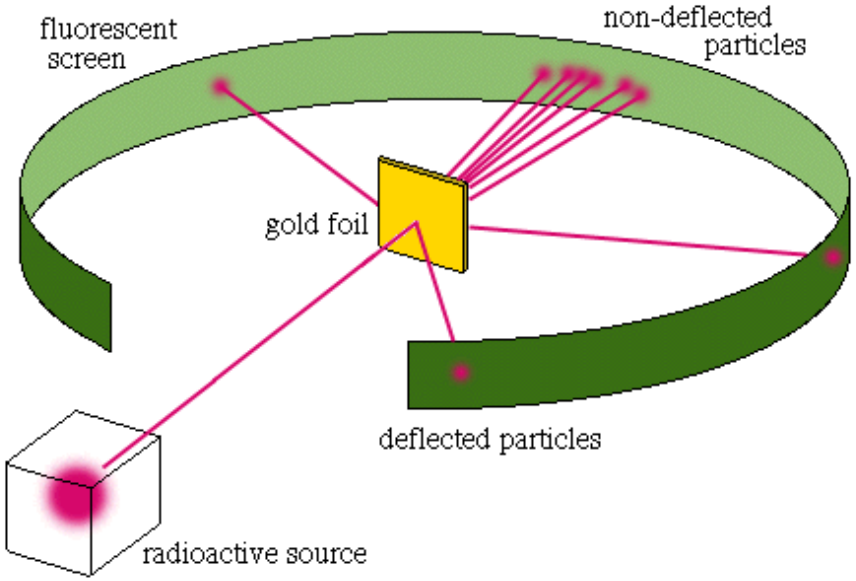

Draw a diagram for Rutherford's Experiment and Explain what it proved about the atomic model.

TABLE 4

#13 - What does Hund's Rule say about electron orbitals?

TABLE 5

#14 - Name an element with similar properties to Magnesium.

TABLE 6

#15 - How do you calculate mass number?

TABLE 7

#16 - How many valance Electrons do the alkali metal elements have?

TABLE 8

#17 – Draw the energy level diagram for carbon and say how many unpaired electrons it has.

TABLE 1

#18 - Compare and Contrast a chemical and physical change and give an example of each.

TABLE 2

#19 - If you have 29.5 moles of sodium and 27.0 moles of chlorine gas, how many moles of sodium chloride can you produce?

TABLE 3

#20 - Classify all of the following Substances as Pure (element or compound) or a mixture (homogenous or heterogeneous).

1. Calcium
2. Cookies and Cream Ice cream
3. Carbon Dioxide
4. Tap Water
5. Neon
6. Kool aid
7. H_2o
8. Salad dressing

TABLE 4

#21 - What is an alpha particle? Provide the symbol, mass, charge, and an example of an element undergoing an alpha decay.

TABLE 5

#22 - How many orbitals in the s,p,d,f shapes?

TABLE 6

#23 - How many valence electrons do the halogens have and what is the charge of their ions?

TABLE 7

#24 - What radioactive emission changes a proton into a neutron?

TABLE 8

#25 - The half-life of thorium-227 is 18.72 days How many days are required for three-fourths of a given amount to decay?

37.44 days

SKIP

#26 - What radioactive emission changes a neutron into a proton?

TABLE 1

#27 - How many protons and neutrons are in the nuclei of Tl-204 atoms?

TABLE 2

#28 - What does the Pauli Exclusion Principle say?

TABLE 3

#29 - How many unpaired electrons are in gold?

TABLE 4

#30 - Magnesium chloride reacts with sodium hydroxide. Predict the products, identify what type of reaction is taking place, and balance the reaction.

TABLE 5

#31 - Neutron initiated fission of U-235 results in the release of 4 beta particles, the formation of Sr-90 and the release of another nucleus. What is the other nucleus?

TABLE 6

#32 - What is the highest energy level in the electron config below.

$$1s^2\ 2s^2\ 2p^6\ 3s^2\ 3p^6\ 4s^2\ 3d^{10}\ 4p^6$$

TABLE

7

#33 - 2.5 grams of $MgCl_2$ is used in the following reaction. How many grams of sodium chloride can you make?

$$MgCl_2 + 2NaOH \rightarrow 2NaCl + Mg(OH)_2$$

TABLE 8

#34 - What is nuclear fission?

TABLE 1

#35 - A substance is known to have a density of 1.39g/ml. If you have 10g of this substance, what volume in L would you have?

TABLE 2

#36 - Which element might form a ion by losing electrons from the s and d orbitals F, S, Li, Ti

TABLE 3

#37 - How many decigrams are in 437 kilograms? Write answer in scientific notation!

TABLE 4

#38 - How many significant figures are in the following values?

612 kg
0.00067 ml
309.4 g

TABLE 5

#39 - What is the atomic radius and its trend on the periodic table? Explain

TABLE 6

#40 - Order these elements from smallest to largest?

Se, S, Cl Na

#41 - Of the elements in the alkaline earth metals which has the highest electronegativity

TABLE 8

#42 - Why does it take less energy to remove an electron as you move down a group?

TABLE 1

#43 - Describe the trend for reactivity of halogens.

TABLE 2

#44 - What is the sum of the charges from the following atoms when they form ions?
Calcium, nitrogen, and strontium

TABLE 3

#45 - What is the molar mass for the hydrocarbon $C_{24}H_{37}O_6$

TABLE 4

#46 - Which molecule has covalent bonding and does not require a double or triple bond?

CO_2, CO, N_2, CF_4

TABLE 5

#47 - What is the formula for copper (IV) sulfate?

TABLE 6

#48 - What is the name of the compound SrO?

TABLE 7

#49 - What type of bond forms between two non metals share electrons?

TABLE 8

#50 - What happens to the electrons during a metallic bond?

TABLE 1

#51 - Draw the Lewis dot structure for BrO_3^-

TABLE 2

#52 - Draw the Lewis dot structure for CH_4

TABLE 3

#53 - What pathway must you take in order to convert grams of substance A to moles of substance B?

TABLE 4

#54 - What kind of reaction is taking place below?

$$Zn + CuCl_2 \rightarrow ZnCl_2 + Cu$$

TABLE 5

#55 - Sodium chloride comes apart. Name the type of reaction, predict the products, and balance the reaction.

TABLE 6

#56 - What kind of reaction is taking place below?

$$Br_2 + FeF_2 \rightarrow FeBr_2 + F_2$$

TABLE 7